KLAY
KIDS LEARNING AND YOU
PREP SCHOOLS AND DAYCARE

ACTIVITY SHEETS

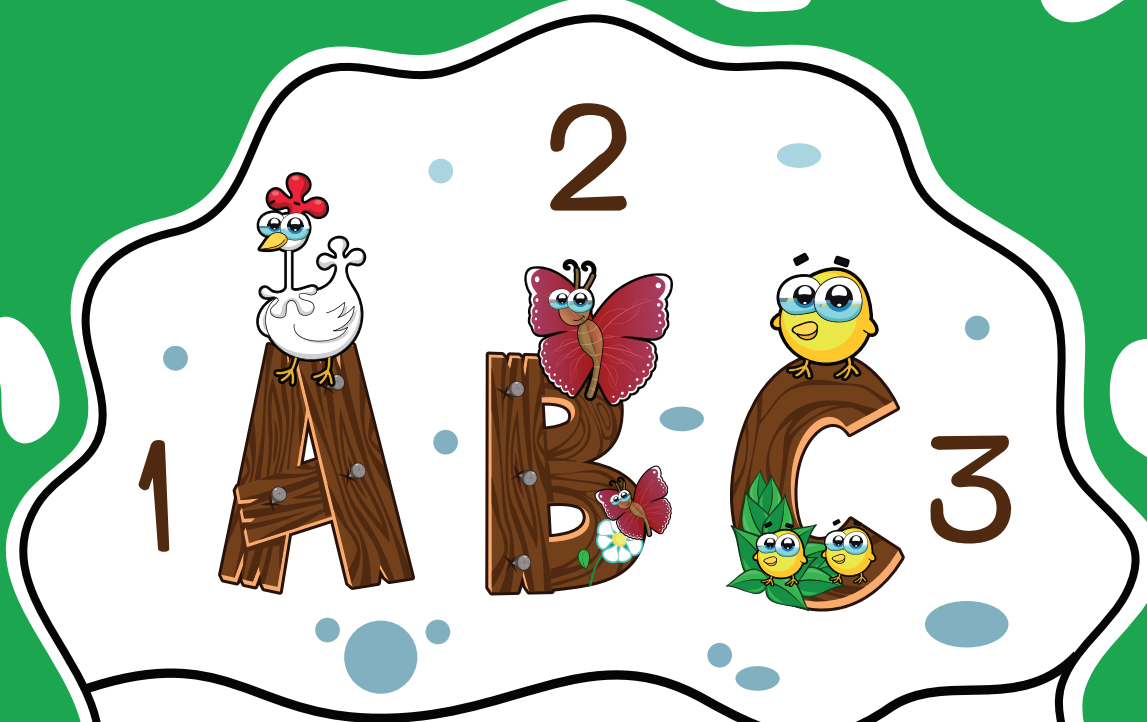

K-1

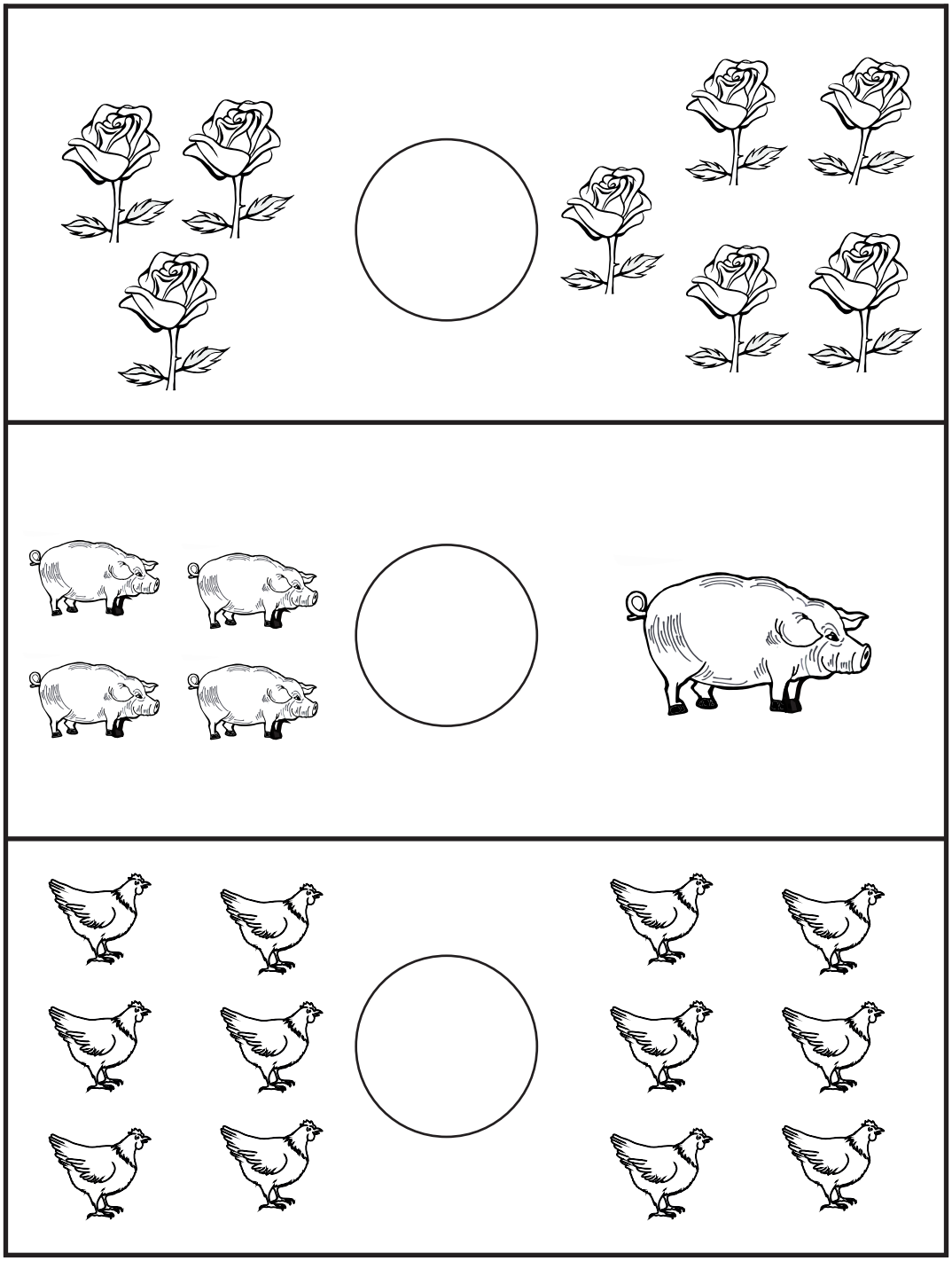

Is it less or more? look at the picture and draw the appropriate symbol >< = in the circle.

Objectives

- Counting skills
- Logical reasoning

Trying	Assisted	Independent
☐	☐	☐

Write the missing numbers to complete the number sequence.

1 ◯ 3 ◯ 5 ◯ 7 ◯ 9

0 ◯ 2 ◯ 4 ◯ 6 ◯ 8 ◯

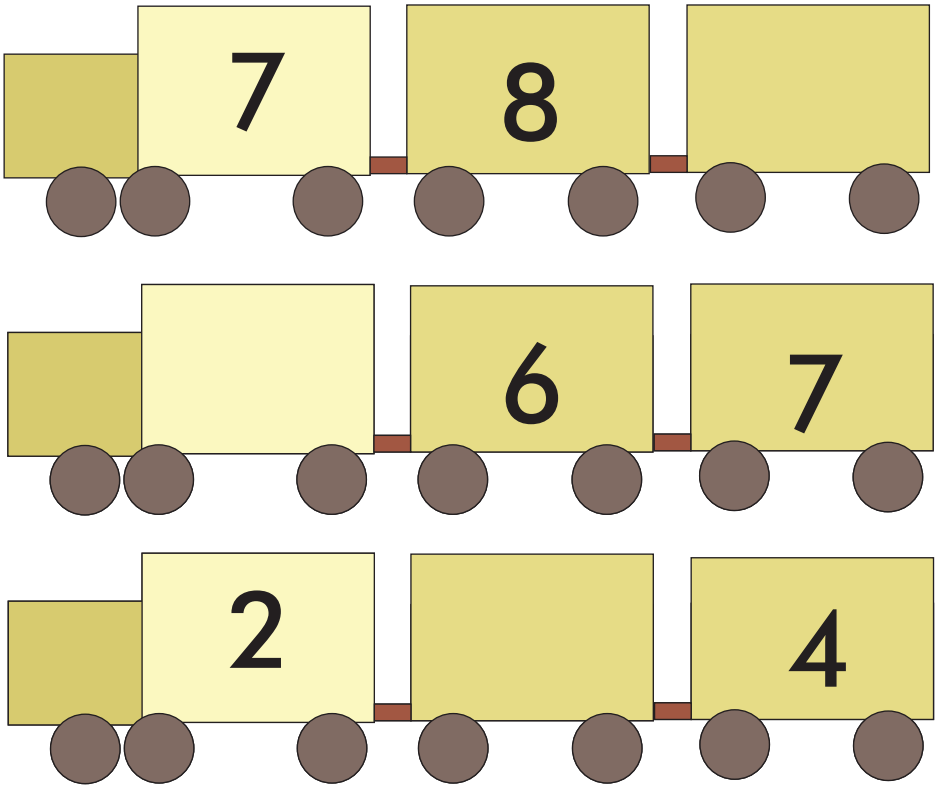

Extension: Write the missing number.

Objectives		Trying	Assisted	Independent
	• Number symbol identfication • Number sequencing	☐	☐	☐