Identify and count the bugs in each jar

Which jar has more butterflies? Circle the number with a crayon.

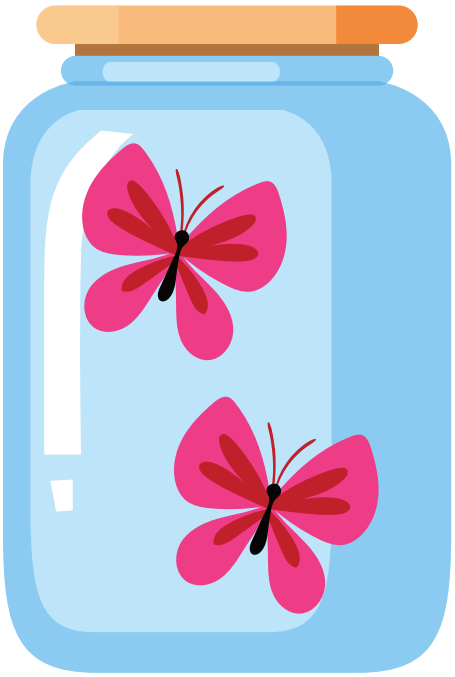

2

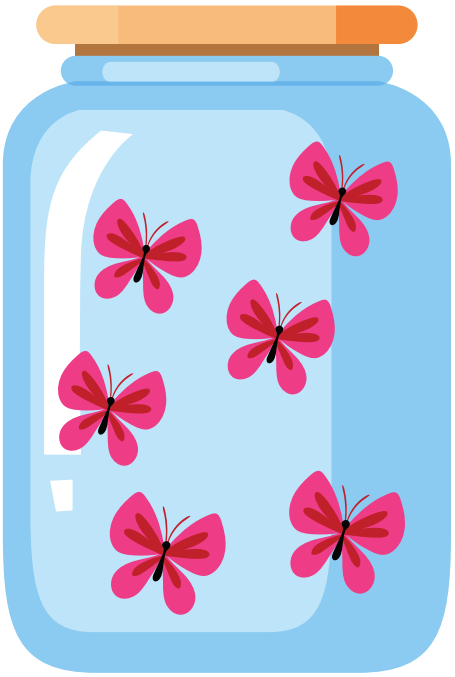

6

Identify and count the bugs in each jar. Which jar has less fireflies ?
Circle the number with a crayon.

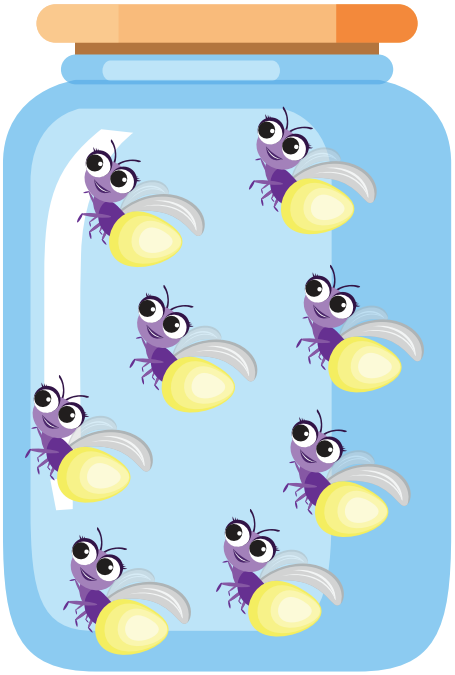

8

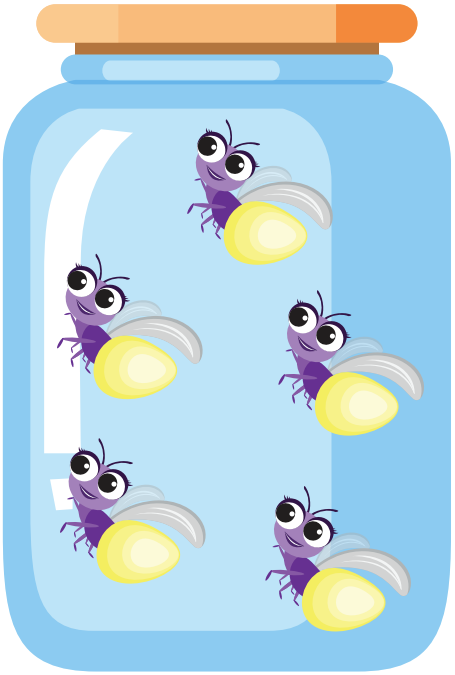

5