Combined Graduate Level Examination-2019 (Tier-I)

Roll Number	
Candidate Name	
Venue Name	iON Digital Zone iDZ Village Adampur Raisen Road
Exam Date	05/03/2020
Exam Time	4:00 PM - 5:00 PM
Subject	CGLE Tier I

Section : **General Intelligence and Reasoning**

Q.1 In a certain code language, 'AUSTERE' is coded as '13102595'. How will 'SETTING' be coded as in that language?

Ans

✗ 1. 11544957

✗ 2. 11522867

✓ 3. 10522957

✗ 4. 10522948

Question ID : **123568221**
Status : **Answered**
Chosen Option : **3**

Q.2 Select the letter-cluster that can replace the question mark (?) in the following series.

TULG, WRPC, ZOTY, CLXU, ?

Ans

✗ 1. GIAQ

✓ 2. FIBQ

✗ 3. FJCQ

✗ 4. FICR

Question ID : **123568222**
Status : **Answered**
Chosen Option : **2**

Q.3

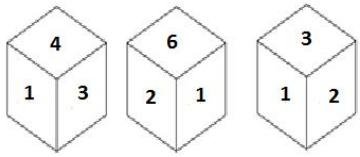

Three different positions of the same dice are shown, the six faces of which are numbered from 1 to 6. Select the number that will be on the face opposite to the one showing '6'.

Ans

✗ 1. 4

✗ 2. 5

✓ 3. 3

✗ 4. 2

Question ID : **123568234**
Status : **Answered**
Chosen Option : **3**

Q.4 In a certain code language, 'FASTER' is written as 'CDPQHO'. How will 'VIOLIN' be written as in that language?

Ans

✗ 1. SKIRKO

✗ 2. RLTILK

✗ 3. SLIRLM

✓ 4. SLRILK

Question ID : **123568220**
Status : **Answered**
Chosen Option : **4**

Q.5 Arrange the following words in a logical and meaningful order.

1. Colonel
2. Field Marshal
3. Brigadier
4. Lieutenant
5. General

Ans

✓ 1. 2, 5, 3, 1, 4

✗ 2. 3, 5, 2, 4, 1

✗ 3. 2, 5, 1, 4, 3

✗ 4. 1, 2, 3, 5, 4

Question ID : **123568215**
Status : **Answered**
Chosen Option : **3**

Q.6 'Criticise' is related to 'Condemn' in the same way as 'Solidarity' is related to '_____'.

Ans

✗ 1. Atrocious

✓ 2. Unity

✗ 3. Guilty

✗ 4. Prosperity

Question ID : **123568218**
Status : **Answered**
Chosen Option : **2**

Q.7 Which of the following Venn diagrams best represents the relationship between the following classes?

Cricketers, Players, Human beings

Ans

✗ 1. 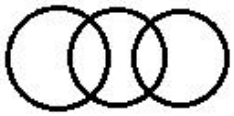

✗ 2. 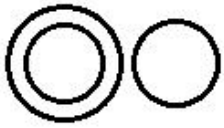

✓ 3. 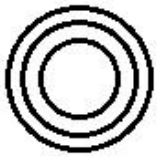

✗ 4. 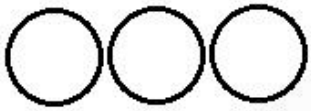

Question ID : **123568238**
Status : **Answered**
Chosen Option : **1**

Q.8 Which two signs and two numbers should be interchanged to make the given equation correct?

$28 - 32 \div 2 \times 8 + 34 = 132$

Ans

✗ 1. × and – ; 8 and 2

✓ 2. + and – ; 32 and 34

✗ 3. × and – ; 32 and 34

✗ 4. + and – ; 28 and 32

Question ID : **123568230**
Status : **Not Answered**
Chosen Option : **--**

Q.9 Select the number that can replace the question mark (?) in the following series.

45, 47, 53, 65, 85, ?

Ans

✔ 1. 115

✘ 2. 145

✘ 3. 130

✘ 4. 105

Question ID : **123568225**
Status : **Answered**
Chosen Option : **1**

Q.10

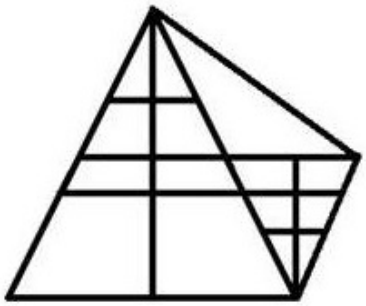

How many triangles are there in the given figure?

Ans

✘ 1. 26

✔ 2. 25

✘ 3. 27

✘ 4. 24

Question ID : **123568233**
Status : **Answered**
Chosen Option : **2**

Q.11 Four letter-clusters have been given, out of which three are alike in some manner and one is different. Select the odd letter-cluster.

Ans

✘ 1. JMPS

✘ 2. ZCFI

✘ 3. ORUX

✔ 4. PSVX

Question ID : **123568216**
Status : **Answered**
Chosen Option : **4**

Q.12 Select the letter that can replace the question mark (?) in the following series.

A, T, E, U, I, V, O, W, ? , X

Ans

✗ 1. Z

✓ 2. U

✗ 3. R

✗ 4. M

Question ID : **123568214**
Status : **Answered**
Chosen Option : **2**

Q.13 Four number-pairs have been given, out of which three are alike in some manner and one is different. Select the number-pair that is different from the rest.

Ans

✗ 1. 7456 : 22

✓ 2. 5121 : 12

✗ 3. 4209 : 15

✗ 4. 8101 : 10

Question ID : **123568227**
Status : **Answered**
Chosen Option : **2**

Q.14

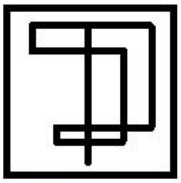

Figure X

Ans

Select the option in which the given figure X is embedded (rotation is not allowed).

✗ 1. 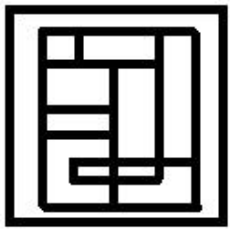

✗ 2. 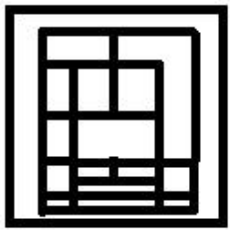

✗ 3. 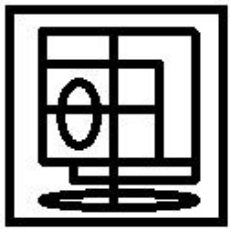

✓ 4. 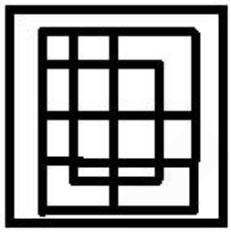

Question ID : **123568235**
Status : **Answered**
Chosen Option : **3**

Q.15 Select the option in which the numbers are related in the same way as are the numbers in the given set.

(8, 7, 407)

Ans

✗ 1. (10, 8, 576)

✗ 2. (12, 8, 555)

✗ 3. (11, 12, 450)

✓ 4. (9, 6, 297)

Question ID : **123568228**
Status : **Not Answered**
Chosen Option : **--**

Q.16 Select the option that is related to the third number in the same way as the second number is related to the first number.

13 : 109 :: 24 : ?

Ans

✗ 1. 194

✓ 2. 197

✗ 3. 216

✗ 4. 201

Question ID : **123568226**
Status : **Answered**
Chosen Option : **2**

Q.17 Four words have been given, out of which three are alike in some manner and one is different. Select the odd word.

Ans

✗ 1. Liver

✓ 2. Renin

✗ 3. Pancreas

✗ 4. Kidney

Question ID : **123568217**
Status : **Answered**
Chosen Option : **2**

Q.18

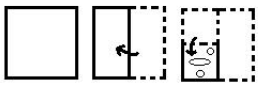

The sequence of folding a piece of paper and the manner in which the folded paper has been cut is shown in the following figures. How would this paper look when unfolded?

Ans

✗ 1. 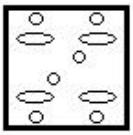

✗ 2. 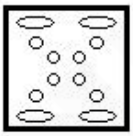

✓ 3. 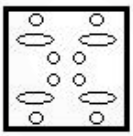

✗ 4. 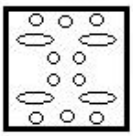

Question ID : **123568237**
Status : **Answered**
Chosen Option : **3**

Q.19 Study the given pattern carefully and select the number that can replace the question mark (?) in it.

42	37	?
18	24	36
252	296	540

Ans

✗ 1. 40

✓ 2. 45

✗ 3. 55

✗ 4. 50

Question ID : **123568229**
Status : **Not Answered**
Chosen Option : **--**

Q.20 In a class of 100 students, every student has passed in one or more of the three subjects, i.e. History, Economics and English. Among all the students, 24 students have passed in English only, 14 students have passed in History only, 11 students have passed in both English and Economics only, and 12 students have passed in both English and History only. A total of 50 students have passed in History. If only 5 students have passed in all three subjects, then how many students have passed in Economics only?

Ans

✗ 1. 10

✗ 2. 18

✗ 3. 20

✓ 4. 15

Question ID : **123568231**
Status : **Not Answered**
Chosen Option : **--**

Q.21 A + B means 'A is the mother of B';

A – B means 'A is the brother of B';

A × B means 'A is the father of B';

A ÷ B means 'A is the daughter of B'.

If, P – K × Y – J ÷ S + R, then which of the following statements is NOT correct?

Ans

✗ 1. K is husband of S.

✓ 2. J is daughter of P.

✗ 3. P is paternal uncle of R.

✗ 4. Y is son of S.

Question ID : **123568223**
Status : **Answered**
Chosen Option : **2**

Q.22 Select the option in which the words share the same relationship as that shared by the given pair of words.

Player : Team

Ans

✗ 1. Purpose : Crowd

✓ 2. Flower : Bouquet

✗ 3. Ant : Bee

✗ 4. Student : Teacher

Question ID : **123568219**
Status : **Answered**
Chosen Option : **2**

gradeup

Q.23

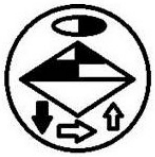

Select the correct mirror image of the given figure when a vertical mirror is placed on the right side of the figure.

Ans

✔ 1.

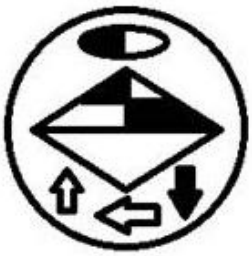

✘ 2.

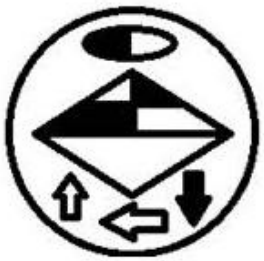

✘ 3.

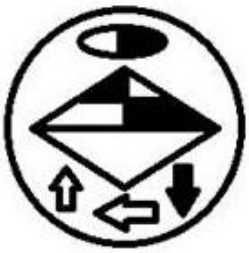

✘ 4.

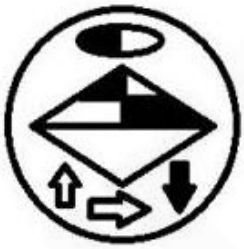

Question ID : **123568236**
Status : **Answered**
Chosen Option : **1**

Q.24 Read the given statements and conclusions carefully. Assuming that the information given in the statements is true, even if it appears to be at variance with commonly known facts, decide which of the given conclusions logically follow(s) from the statements.

Statements:

1. No bottle is a pen.

2. All jugs are bottles.

Conclusions:

I. Some jugs are pens.

II. No jug is pen.

III. Some bottles are jugs.

Ans

✔ 1. Only conclusions II and III follow.

✘ 2. Either conclusion I or II follows.

✘ 3. All conclusions I, II and III follow.

✘ 4. Conclusion III and either conclusion I or II follow.

Question ID : **123568224**
Status : **Answered**
Chosen Option : **1**

Q.25

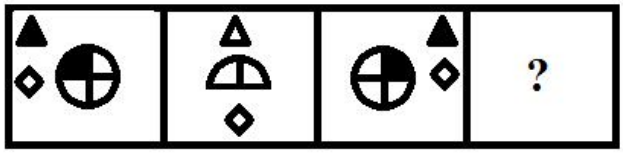

Select the figure that can replace the question mark (?) in the following series.

Ans

✔ 1. 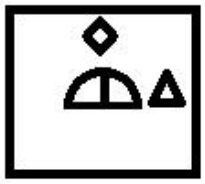

✘ 2. 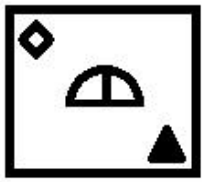

✘ 3. 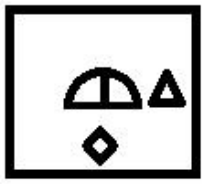

✘ 4. 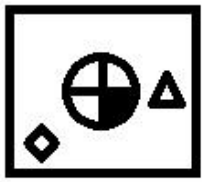

Question ID : **123568232**
Status : **Answered**
Chosen Option : **1**

Section : **General Awareness**

Q.1 Which of the following acids is NOT present in grapes?

Ans

✔ 1. Acetic acid

✘ 2. Tartaric acid

✘ 3. Malic acid

✘ 4. Citric acid

Question ID : **123568247**
Status : **Answered**
Chosen Option : **3**

Q.2 **In which of the following states was the 12th naval exercise 'Naseem-Al-Bahr' between India and Oman held?**

Ans

✗ 1. Tamilnadu

✓ 2. Goa

✗ 3. Kerala

✗ 4. Gujarat

Question ID : **123568263**
Status : **Not Answered**
Chosen Option : **--**

Q.3 **Who among the following Indian weightlifters has been banned for four years by NADA after being found guilty of a doping violation during the 34th Women Senior National Weightlifting Championship held at Vishakhapatnam?**

Ans

✗ 1. Seema

✗ 2. Sanamacha Thingbaijani Chanu

✓ 3. Sarbjeet Kaur

✗ 4. Satheesha Rai

Question ID : **123568260**
Status : **Not Answered**
Chosen Option : **--**

Q.4 **In memory of whom is the Madhavpur Mela of Gujarat celebrated?**

Ans

✓ 1. Lord Krishna and Rukmini

✗ 2. Lord Shiva and Parvati

✗ 3. Lord Krishna and Radha

✗ 4. Lord Krishna and Draupadi

Question ID : **123568239**
Status : **Answered**
Chosen Option : **3**

Q.5 **Which of the following Viceroys of India addressed the Bengal famine of 1943 by ordering the army to distribute relief supplies to the starving rural Bengalis?**

Ans

✗ 1. Lord Mountbatten

✓ 2. Lord Linlithgow

✗ 3. Lord Wavell

✗ 4. Lord Willington

Question ID : **123568254**
Status : **Answered**
Chosen Option : **2**

Q.6 How many national highways were merged to form National Highway 44 (NH 44)?

Ans
1. 5
2. 4
3. 7
4. 6

Question ID : **123568248**
Status : **Not Answered**
Chosen Option : **--**

Q.7 Who was honoured with the 1st recipient of the Muppavarapu National Award for Social Service at Hyderabad on 9th January 2020?

Ans
1. Dr. Gutta Muniratnam
2. Chandra Pal Singh Yadav
3. Dr. Mankombu Sambasivan Swaminathan
4. Uttam Prakash Agarwal

Question ID : **123568255**
Status : **Answered**
Chosen Option : **3**

Q.8 Which of the following academies organise the Tansen Sangeet Samaroh in Gwalior?

Ans
1. Ustad Alauddin Khan Kala Evam Sangeet Academy
2. Ravindra Jain Sangeet Academy
3. Renuka Sangeet Academy
4. Muntirama Sangeet Academy

Question ID : **123568240**
Status : **Not Answered**
Chosen Option : **--**

Q.9 Which of the following is used to control pest fish?

Ans
1. Herbicides
2. Predacides
3. Ovicides
4. Piscicides

Question ID : **123568246**
Status : **Not Answered**
Chosen Option : **--**

Q.10 The International Naval event 'Milan' is scheduled to be held in _____ in March 2020.

Ans
1. Kochi
2. Mumbai
3. Kolkata
4. Visakhapatnam

Question ID : **123568261**
Status : **Not Answered**
Chosen Option : **--**

Q.11 In which of the following cities is the tomb of Rani of Jhansi situated?

Ans
1. Ujjain
2. Indore
3. Gwalior
4. Jabalpur

Question ID : **123568251**
Status : **Answered**
Chosen Option : **4**

Q.12 Berach River, a southern-side tributary of Banas River, originates from the hills in which of the following districts of Rajasthan?

Ans
1. Bharatpur
2. Jaisalmer
3. Bikaner
4. Udaipur

Question ID : **123568250**
Status : **Not Answered**
Chosen Option : **--**

Q.13 What is the ranking of India in the World Economic Forums (WEF)'s World Travel, Tourism Competitiveness Index for the year 2019?

Ans
1. 31
2. 34
3. 39
4. 37

Question ID : **123568262**
Status : **Answered**
Chosen Option : **1**

Q.14 Which of the following authorities launched PPRTMS (Political Parties Registration Tracking Management System)?

Ans
✔ 1. Election Commission of India
✘ 2. The Supreme Court
✘ 3. National Human Rights Commission
✘ 4. The Union Public Service Commission

Question ID : **123568257**
Status : **Answered**
Chosen Option : **1**

Q.15 Who among the following has been appointed as Director of National Book Trust on 11th January 2020?

Ans
✘ 1. Leela Samson
✘ 2. Rita Chowdhury
✘ 3. Gobinde Prashad Sharma
✔ 4. Lt Col Yuvraj Malik

Question ID : **123568256**
Status : **Not Answered**
Chosen Option : **--**

Q.16 Which of the following is used as a substitute of mercury in thermometers?

Ans
✘ 1. Selenium
✘ 2. Arsenic
✔ 3. Galinstan
✘ 4. Bromine

Question ID : **123568244**
Status : **Answered**
Chosen Option : **2**

Q.17 Who among the following scientists invented the Cotton Gin?

Ans
✘ 1. Norman Borlaugh
✘ 2. George Washington Carver
✔ 3. Eli Whitney
✘ 4. Sonny Perdue

Question ID : **123568245**
Status : **Not Answered**
Chosen Option : **--**

Q.18 Which of the following companies has roped in cricketer Harbhajan Singh as its brand ambassador in 2019?

Ans
✔ 1. Brune & Bareskin
✘ 2. PUMA
✘ 3. Reebok
✘ 4. TAFE

Question ID : **123568259**
Status : **Answered**
Chosen Option : **1**

Q.19 Who among the following founded the Bombay Stock Exchange?

Ans
✘ 1. Ashiskumar Chauhan
✘ 2. Roychand Deepchand
✔ 3. Premchand Roychand
✘ 4. Vikramjit Sen

Question ID : **123568241**
Status : **Answered**
Chosen Option : **4**

Q.20 Under which Article of the Indian Constitution are special provisions provided to language spoken in a section of the population?

Ans
✘ 1. Article 357
✔ 2. Article 347
✘ 3. Article 374
✘ 4. Article 337

Question ID : **123568258**
Status : **Not Answered**
Chosen Option : **--**

Q.21 In which of the following years was the Congress Socialist Party (CSP) founded?

Ans
✘ 1. 1943
✘ 2. 1914
✘ 3. 1924
✔ 4. 1934

Question ID : **123568252**
Status : **Answered**
Chosen Option : **4**

Q.22 Who among the following is the chairman of the 15th Finance Commission of India?

Ans
1. Subhash Chandra Garg
2. NK Singh
3. Arvind Mehta
4. Ramesh Chand

Question ID : **123568242**
Status : **Answered**
Chosen Option : **2**

Q.23 According to data available as of 2019, how many national parks are situated in India?

Ans
1. 140
2. 104
3. 115
4. 131

Question ID : **123568249**
Status : **Not Answered**
Chosen Option : **--**

Q.24 Who among the following conceived the Kakori train robbery in 1925?

Ans
1. Baikuntha Shukla
2. Manmath Nath Gupta and Matangini Hazra
3. Ubaidullah Sindhi
4. Ram Prasad Bismil and Ashfaqullah Khan

Question ID : **123568253**
Status : **Answered**
Chosen Option : **4**

Q.25 Which of the following is also known as Epsom salt?

Ans
1. Calcium Sulphate
2. Sodium Sulphate
3. Ferrous Sulphate
4. Magnesium Sulphate

Question ID : **123568243**
Status : **Answered**
Chosen Option : **3**

Section : **Quantitative Aptitude**

Q.1 The following table shows the income (in rupees) for a particular month, together with their source, in respect of 5 employees (A, B, C, D and E).

	A	B	C	D	E
Salary	52,000	48,500	42,000	31,000	25,000
Overtime	0	0	1,500	2,500	3,200
Arrears	5,500	4,500	4,000	3,000	1,500
Bonus	3,500	3,000	2,500	2,000	2,000
Miscellaneous income	5,000	3,000	2,000	1,500	0
Total	66,000	59,000	52,000	40,000	31,700

How many employees got more arrears than the average arrears received by all the employees?

Ans

✔ 1. 3

✘ 2. 4

✘ 3. 2

✘ 4. 1

Question ID : **123568287**
Status : **Not Answered**
Chosen Option : **--**

Q.2 A certain amount of money at compound interest grows to ₹66,550 in 3 years and ₹73,205 in 4 years. The rate per cent per annum is:

Ans

✘ 1. 9%

✘ 2. 5%

✘ 3. 11%

✔ 4. 10%

Question ID : **123568271**
Status : **Answered**
Chosen Option : **4**

Q.3 $(a+b+c-d)^2-(a-b-c+d)^2=?$

Ans

✘ 1. $4a(b+c+d)$

✔ 2. $4a(b+c-d)$

✘ 3. $2a(b+c-d)$

✘ 4. $2a(b+c+d)$

Question ID : **123568275**
Status : **Not Answered**
Chosen Option : **--**

Q.4 The value of $\sqrt{tan^2 60° + sin 90°} - 2\tan 45°$ is:

Ans
1. 4
2. 0
3. 1
4. 2

Question ID : **123568283**
Status : **Answered**
Chosen Option : **2**

Q.5 A furniture shopkeeper allows a discount of 16% on the marked price on the goods to his customers and still gains 20%. What is the marked price of a dining table, which costs the shopkeeper ₹11,900?

Ans
1. ₹15,000
2. ₹12,376
3. ₹16,000
4. ₹17,000

Question ID : **123568267**
Status : **Answered**
Chosen Option : **4**

Q.6 The following table shows the number of students enrolled in different faculties in a college.

Science		Arts		Commerce		Vocational	
Girls	Boys	Girls	Boys	Girls	Boys	Girls	Boys
32	18	28	45	42	42	13	30

The percentage of students studying in faculties other than Science is:

Ans
1. 20%
2. 80%
3. 60%
4. 75%

Question ID : **123568288**
Status : **Answered**
Chosen Option : **2**

Q.7

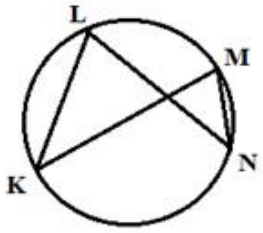

In the given figure, if $\angle KLN = 58°$, then $\angle KMN = ?$

Ans

✗ 1. $42°$

✗ 2. $26°$

✗ 3. $32°$

✓ 4. $58°$

Question ID : **123568278**
Status : **Answered**
Chosen Option : **4**

Q.8 If angles of a triangle are in the ratio of 2 : 3 : 4, then the measure of the smallest angle is:

Ans

✓ 1. $40°$

✗ 2. $50°$

✗ 3. $20°$

✗ 4. $30°$

Question ID : **123568280**
Status : **Answered**
Chosen Option : **1**

Q.9 The value of $cos0°cos30°cos45°cos60°cos90°$ is:

Ans

✗ 1. $\frac{\sqrt{6}}{8}$

✓ 2. 0

✗ 3. 5

✗ 4. 3

Question ID : **123568284**
Status : **Answered**
Chosen Option : **2**

Q.10 The price of sugar is increased by 20%. By what percentage must one cut down on the consumption of sugar, so that no extra amount has to be incurred on sugar?

Ans

✗ 1. 20%

✗ 2. 80%

✗ 3. $83\frac{1}{3}\%$

✓ 4. $16\frac{2}{3}\%$

Question ID : **123568268**
Status : **Answered**
Chosen Option : **4**

Q.11 A certain amount is divided among Sunita, Amit and Vibha in the ratio of 2 : 3 : 4. If Vibha gets ₹14,416, then the total amount is:

Ans

✗ 1. ₹16,219

✓ 2. ₹32,436

✗ 3. ₹43,248

✗ 4. ₹3,604

Question ID : **123568270**
Status : **Answered**
Chosen Option : **2**

Q.12 The perimeter of a square is 64 cm. Its area will be:

Ans

✗ 1. 32 cm^2

✓ 2. 256 cm^2

✗ 3. 8 cm^2

✗ 4. 128 cm^2

Question ID : **123568274**
Status : **Answered**
Chosen Option : **2**

Q.13 Sixteen men can finish a work in 8 days. Eight men and nine women working together can finish the same work in 10 days. In how many days will twenty women finish the same work?

Ans

✗ 1. 13

✓ 2. 12

✗ 3. 9

✗ 4. 11

Question ID : **123568272**
Status : **Answered**
Chosen Option : **3**

Q.14

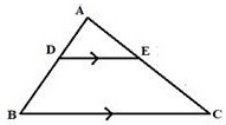

In the given figure, if $DE \parallel BC$, AD = 2.5 cm, DB = 3.5 cm and EC = 4.2 cm, then the measure of AC is:

Ans

✔ 1. 7.2 cm

✘ 2. 7.4 cm

✘ 3. 3.2 cm

✘ 4. 3 cm

Question ID : **123568281**
Status : **Answered**
Chosen Option : **1**

Q.15 The following table shows the monthly salaries (in ₹) of 50 families.

Salary (in ₹)	25,000 - 30,000	30,000 - 35,000	35,000 - 40,000	40,000 - 45,000	45,000 - 50,000
Number of families	6	12	9	19	4

How many families have a monthly salary less than ₹40,000?

Ans

✘ 1. 46

✘ 2. 18

✘ 3. 9

✔ 4. 27

Question ID : **123568286**
Status : **Answered**
Chosen Option : **4**

Q.16 If $\tan\theta - \cot\theta = \operatorname{cosec}\theta, 0° < \theta < 90°$, then what is the value of $\frac{2\tan\theta - \cos\theta}{\sqrt{3}\cot\theta + \sec\theta}$?

Ans

✘ 1. $\frac{3\sqrt{3}-1}{6}$

✘ 2. $\frac{2(2\sqrt{3}-1)}{3}$

✔ 3. $\frac{4\sqrt{3}-1}{6}$

✘ 4. $\frac{2\sqrt{3}-1}{3}$

Question ID : **123568282**
Status : **Not Answered**
Chosen Option : **--**

Q.17 The heights of some girls in a school were noted and the data obtained are as shown in the table.

Height (in cm)	125 - 130	130 - 135	135 - 140	140 - 145	145 - 150	150 - 155
Number of girls	12	16	20	29	15	8

How many girls have a height of 135 cm or more but less than 150 cm?

Ans

✗ 1. 80

✗ 2. 35

✗ 3. 88

✓ 4. 64

Question ID : **123568285**
Status : **Answered**
Chosen Option : **4**

Q.18 The greatest number which should be replace '*' in the number 146*48 to make it divisible by 8 is:

Ans

✗ 1. 0

✗ 2. 9

✓ 3. 8

✗ 4. 2

Question ID : **123568264**
Status : **Answered**
Chosen Option : **3**

Q.19 The average height of 5 boys is 175 cm. A sixth boy joined the group and the average height of all the boys in the group now increased by one centimetre. The height of the sixth boy is:

Ans

✗ 1. 179 cm

✗ 2. 175 cm

✗ 3. 180 cm

✓ 4. 181 cm

Question ID : **123568266**
Status : **Answered**
Chosen Option : **4**

Q.20 If $x - \frac{1}{x} = 11$, then $x^3 - \frac{1}{x^3}$ is:

Ans

✗ 1. 1474

✗ 2. 1188

✓ 3. 1364

✗ 4. 1298

Question ID : **123568277**
Status : **Answered**
Chosen Option : **3**

Q.21

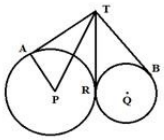

In the figure, Two circles with centres P and Q touch externally at R. Tangents AT and BT meet the common tangent TR at T. If AP = 6 cm and PT = 10 cm, then BT = ?

Ans

✔ 1. 8 cm

✘ 2. 6 cm

✘ 3. 10 cm

✘ 4. 12 cm

Question ID : **123568279**
Status : **Answered**
Chosen Option : **1**

Q.22 The distance between two stations, A and B, is 428 km. A train starts from station 'A' at 6:00 a.m. and moves towards station 'B' at an average speed of 48 km/h. Another train starts from station 'B' at 6:20 a.m. and moves towards station 'A' at an average speed of 55 km/h. At what time will the trains meet?

Ans

✘ 1. 9:40 a.m.

✔ 2. 10:20 a.m.

✘ 3. 10:40 a.m.

✘ 4. 10:00 a.m.

Question ID : **123568273**
Status : **Answered**
Chosen Option : **2**

Q.23 Sudhir purchased a laptop for ₹42,000 and a scanner-cum-printer for ₹8,000. He sold the laptop for a 10% profit and the scanner-cum-printer for a 5% profit. What is his profit percentage?

Ans

✘ 1. 15%

✔ 2. $9\frac{1}{5}\%$

✘ 3. $7\frac{1}{2}\%$

✘ 4. $9\frac{2}{5}\%$

Question ID : **123568269**
Status : **Answered**
Chosen Option : **3**

Q.24 The value of $-1+\frac{1}{4}\div\frac{1}{2}\times 2+5$ is:

Ans

✗ 1. 2

✓ 2. 5

✗ 3. $\frac{17}{4}$

✗ 4. $-\frac{7}{2}$

Question ID : **123568265**
Status : **Answered**
Chosen Option : **2**

Q.25 The coefficient of x^2 in $(2x+y)^3$ is:

Ans

✓ 1. $12y$

✗ 2. 12

✗ 3. 8

✗ 4. $12y^2$

Question ID : **123568276**
Status : **Answered**
Chosen Option : **3**

Section : **English Comprehension**

Q.1 Given below are four jumbled sentences. Out of the given options pick the one that gives their correct order.

A. There are many gadgets that are operated by a remote control and contain a silicon chip.
B. This produces an infra-red beam, made up of electromagnetic waves.
C. When a button is pressed on the remote control, the chip sets off an electronic vibration.
D. The beam carries a coded signal for operating the systems.

Ans

✗ 1. ACDB

✓ 2. ACBD

✗ 3. BACD

✗ 4. ADCB

Question ID : **123568302**
Status : **Answered**
Chosen Option : **2**

Q.2 **In the sentence identify the segment which contains the grammatical error.**

Lucy has already cut the cake when we reached the party hall.

Ans

✔ 1. cut the cake

✘ 2. Lucy has already

✘ 3. when we reached

✘ 4. the party hall

Question ID : **123568289**
Status : **Answered**
Chosen Option : **3**

Q.3 **Select the passive form of the given sentence.**

People claim to have seen the wild and mad elephant in several cities.

Ans

✔ 1. The wild and mad elephant is claimed to have been seen in several cities.

✘ 2. The wild and mad elephant was claimed to be seen by people in several cities.

✘ 3. The wild and mad elephant has been claimed to be seen by the people in several cities.

✘ 4. The wild and mad elephant is being claimed to be seen in several cities.

Question ID : **123568291**
Status : **Answered**
Chosen Option : **3**

Q.4 **Select the most appropriate word to fill in the blank.**

Health should be our first priority and should never be _____.

Ans

✔ 1. neglected

✘ 2. discarded

✘ 3. declined

✘ 4. suspended

Question ID : **123568313**
Status : **Answered**
Chosen Option : **1**

Q.5 **Select the most appropriate word to fill in the blank.**

A colour blind person is not able to _____ between colours.

Ans

✔ 1. distinguish

✘ 2. define

✘ 3. observe

✘ 4. glance

Question ID : **123568314**
Status : **Answered**
Chosen Option : **1**

Q.6 **Select the most appropriate option to substitute the underlined segment in the given sentence. If no substitution is required, select No improvement.**

I wish <u>if I was the</u> Principal of my school.

Ans

✗ 1. No improvement

✗ 2. that I am

✗ 3. If I had been

✓ 4. I were

Question ID : **123568294**
Status : **Answered**
Chosen Option : **1**

Comprehension:

In the following passage some words have been deleted. Fill in the blanks with the help of the alternatives given. Select the most appropriate option for each blank.

Corruption is one of the (1)_____ problems of our country. It is an act done with (2)_____ to gain some undue advantages, inconsistent with official duty. Government has (3)_____ many schemes for the welfare of the people but corruption seems impossible to be (4)_____ India can become a corruption-free nation only when all the citizens (5)_____ rules and regulations with a strong will power and cooperate whole heartedly.

SubQuestion No : 7

Q.7 **Select the most appropriate option for blank No. 1.**

Ans

✗ 1. strong

✗ 2. powerful

✓ 3. major

✗ 4. minor

Question ID : **123568296**
Status : **Answered**
Chosen Option : **3**

Comprehension:

In the following passage some words have been deleted. Fill in the blanks with the help of the alternatives given. Select the most appropriate option for each blank.

Corruption is one of the (1)_____ problems of our country. It is an act done with (2)_____ to gain some undue advantages, inconsistent with official duty. Government has (3)_____ many schemes for the welfare of the people but corruption seems impossible to be (4)_____ India can become a corruption-free nation only when all the citizens (5)_____ rules and regulations with a strong will power and cooperate whole heartedly.

SubQuestion No : 8

Q.8 **Select the most appropriate option for blank No. 2.**

Ans

✗ 1. compulsion

✗ 2. intuition

✗ 3. passion

✓ 4. intention

Question ID : **123568297**
Status : **Answered**
Chosen Option : **4**

Comprehension:

In the following passage some words have been deleted. Fill in the blanks with the help of the alternatives given. Select the most appropriate option for each blank.

Corruption is one of the (1)_____ problems of our country. It is an act done with (2)_____ to gain some undue advantages, inconsistent with official duty. Government has (3)_____ many schemes for the welfare of the people but corruption seems impossible to be (4)_____ India can become a corruption-free nation only when all the citizens (5)_____ rules and regulations with a strong will power and cooperate whole heartedly.

SubQuestion No : 9

Q.9 Select the most appropriate option for blank No. 3.

Ans

✗ 1. written

✗ 2. concealed

✓ 3. announced

✗ 4. denounced

Question ID : **123568298**
Status : **Answered**
Chosen Option : **3**

Comprehension:

In the following passage some words have been deleted. Fill in the blanks with the help of the alternatives given. Select the most appropriate option for each blank.

Corruption is one of the (1)_____ problems of our country. It is an act done with (2)_____ to gain some undue advantages, inconsistent with official duty. Government has (3)_____ many schemes for the welfare of the people but corruption seems impossible to be (4)_____ India can become a corruption-free nation only when all the citizens (5)_____ rules and regulations with a strong will power and cooperate whole heartedly.

SubQuestion No : 10

Q.10 Select the most appropriate option for blank No. 4.

Ans

✓ 1. eliminated

✗ 2. initiated

✗ 3. permitted

✗ 4. created

Question ID : **123568299**
Status : **Answered**
Chosen Option : **1**

Comprehension:

In the following passage some words have been deleted. Fill in the blanks with the help of the alternatives given. Select the most appropriate option for each blank.

Corruption is one of the (1)_____ problems of our country. It is an act done with (2)_____ to gain some undue advantages, inconsistent with official duty. Government has (3)_____ many schemes for the welfare of the people but corruption seems impossible to be (4)_____ India can become a corruption-free nation only when all the citizens (5)_____ rules and regulations with a strong will power and cooperate whole heartedly.

SubQuestion No : 11

Q.11 Select the most appropriate option for blank No. 5.

Ans

✗ 1. break

✓ 2. follow

✗ 3. disobey

✗ 4. reject

Question ID : **123568300**
Status : **Answered**
Chosen Option : **2**

Q.12 Given below are four jumbled sentences. Out of the given options pick the one that gives their correct order.

A. It is called the atmosphere.
B. All parts of the earth are surrounded by air.
C. Living beings breathe in and breathe out the air all the time.
D. This process is called respiration.

Ans

✓ 1. BACD

✗ 2. DACB

✗ 3. CBAD

✗ 4. ACDB

Question ID : **123568301**
Status : **Answered**
Chosen Option : **1**

Q.13 Select the correctly spelt word.

Ans

✓ 1. Commemorate

✗ 2. Comemorate

✗ 3. Commemmorate

✗ 4. Comemmorate

Question ID : **123568312**
Status : **Answered**
Chosen Option : **1**

Q.14 Select the most appropriate meaning of the given Idiom.

Hobson's Choice

Ans

✔ 1. An apparently free choice where there is no real alternative

✘ 2. To exercise the choice to surrender before the enemy

✘ 3. To be in an aggressive mood when facing a challenge

✘ 4. To challenge an unworthy opponent

Question ID : **123568308**
Status : **Not Answered**
Chosen Option : **--**

Q.15 Select the most appropriate option to substitute the underlined segment in the given sentence. If no substitution is required, select No improvement.

Amit has <u>the good command on</u> English as he was born and brought up in England.

Ans

✔ 1. a good command over

✘ 2. No improvement

✘ 3. a better command of

✘ 4. the best command in

Question ID : **123568293**
Status : **Answered**
Chosen Option : **1**

Q.16 Select the indirect narration of the given sentence.

He said to me," What time do the banks open and close?"

Ans

✔ 1. He asked me what time the banks opened and closed.

✘ 2. He said me what time did the banks open and close.

✘ 3. He wanted to know what time the banks open and close.

✘ 4. He asked me what time do the banks open and close.

Question ID : **123568292**
Status : **Answered**
Chosen Option : **1**

Q.17 Select the most appropriate synonym of the given word.

Deficiency

Ans

✘ 1. Abundance

✘ 2. Efficiency

✘ 3. Sufficiency

✔ 4. Inadequacy

Question ID : **123568303**
Status : **Answered**
Chosen Option : **4**

Q.18 Select the most appropriate antonym of the given word.

Sluggish

Ans

✗ 1. Weak

✗ 2. Sedentary

✗ 3. Dull

✓ 4. Active

Question ID : **123568305**
Status : **Answered**
Chosen Option : **4**

Q.19 Select the correctly spelt word.

Ans

✗ 1. Definate

✗ 2. Definiet

✗ 3. Definete

✓ 4. Definite

Question ID : **123568311**
Status : **Answered**
Chosen Option : **4**

Q.20 Select the most appropriate antonym of the given word.

Hostile

Ans

✓ 1. Amiable

✗ 2. Violent

✗ 3. Adverse

✗ 4. Unfavourable

Question ID : **123568306**
Status : **Not Answered**
Chosen Option : **--**

Q.21 Select the most appropriate word that means the same as the group of words given.

A short story with a moral, usually with animals as characters.

Ans

✗ 1. Hymn

✗ 2. Parody

✓ 3. Fable

✗ 4. Ode

Question ID : **123568309**
Status : **Answered**
Chosen Option : **1**

Q.22 Select the most appropriate word that means the same as the group of words given.

Enclosed area where aircraft are kept and repaired

Ans

✗ 1. Harbinger

✓ 2. Hangar

✗ 3. Hanger

✗ 4. Hose

Question ID : **123568310**
Status : **Answered**
Chosen Option : **2**

Q.23 Select the most appropriate meaning of the given Idiom.

To add fuel to the fire.

Ans

✓ 1. To make a bad situation worse

✗ 2. Calm down the situation

✗ 3. Exploit someone

✗ 4. Simplify the problem

Question ID : **123568307**
Status : **Answered**
Chosen Option : **1**

Q.24 Select the most appropriate synonym of the given word.

Catastrophic

Ans

✗ 1. Mysterious

✗ 2. Tough

✓ 3. Disastrous

✗ 4. Delicate

Question ID : **123568304**
Status : **Answered**
Chosen Option : **2**

Q.25 Identify the part of the sentence that contains the grammatical error.

One of the greatest responsibilities of a scientist is that his discoveries and inventions are utilized to the overall development of the nation.

Ans

✗ 1. development of the nation

✓ 2. are utilized to the overall

✗ 3. is that his discoveries and inventions

✗ 4. One of the greatest responsibilities of a scientist

Question ID : **123568290**
Status : **Answered**
Chosen Option : **3**